Name:_____

What weighs more than an APPLE?

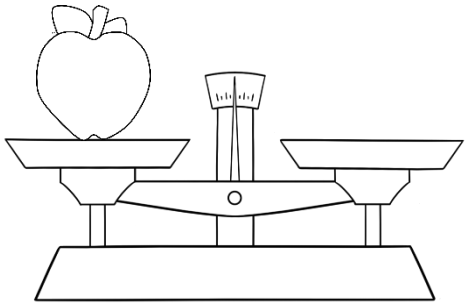

Does it weigh more or less than an apple?	More	Less
Orange		
Pinecone		
Rock		
Lemon		

Name:_____

What weighs more than an APPLE?

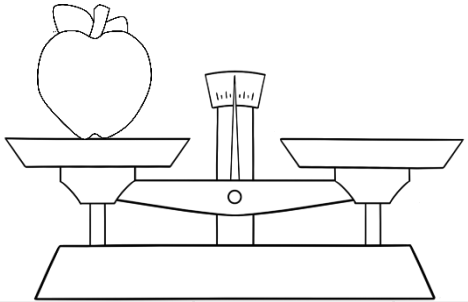

Does it weigh more or less than an apple?	More	Less
Orange		
Pinecone		
Rock		
Lemon		